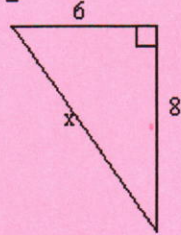
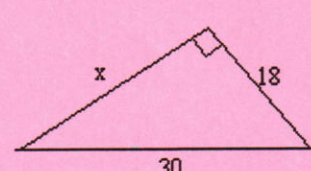
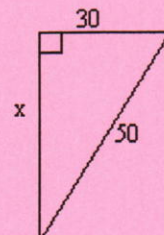
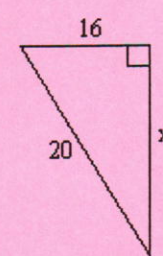
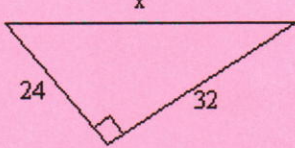
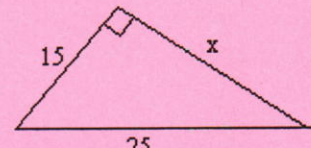
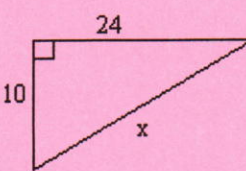
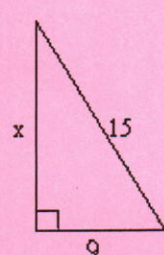


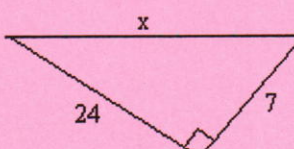
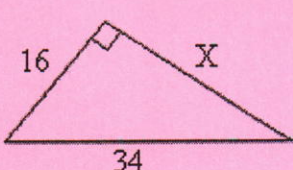


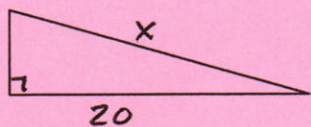
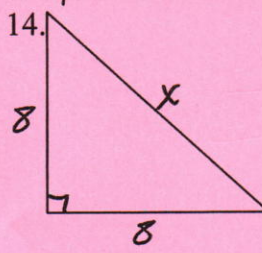
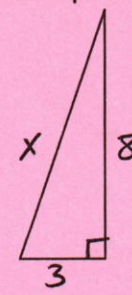
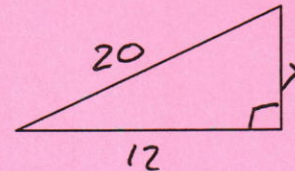
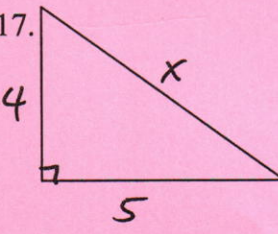
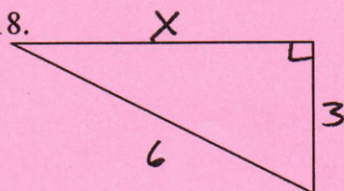
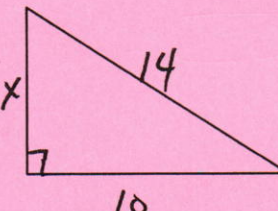
NICE ANSWERS

Find the missing side. Write the equation or give the "Pythagorean Triple" used.

1. 
2. 
3. 
4. 
5. 
6. 
7. 
8. 
9. 
10. 
11. 
12. 

UGLY ANSWERS

Find the missing side. Write the equation used. Round answers to 1 decimal place.

13. 
14. 
15. 
16. 
17. 
18. 
19. 
20. 